States of Matter: Reversible Changes

reversible ↔ **irreversible** →

Using the key above, draw the correct arrow between the pictures. Write whether each transformation is **a reversible** or **an irreversible** change.

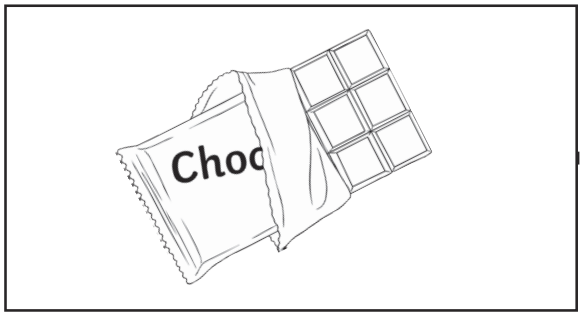

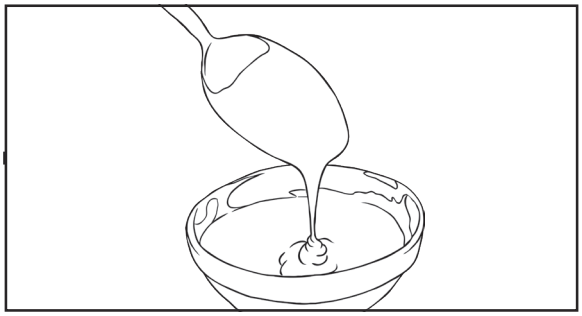

Melting chocolate is _____ change.

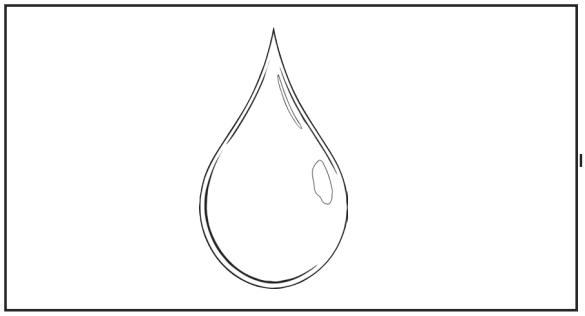

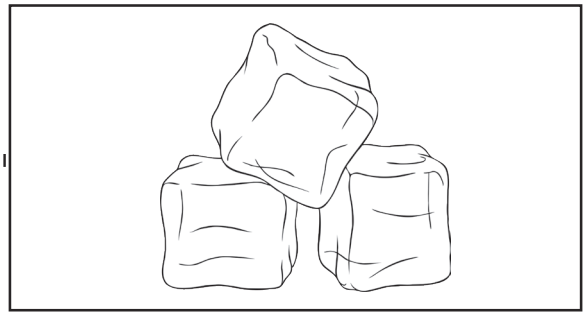

Freezing water is _____ change.

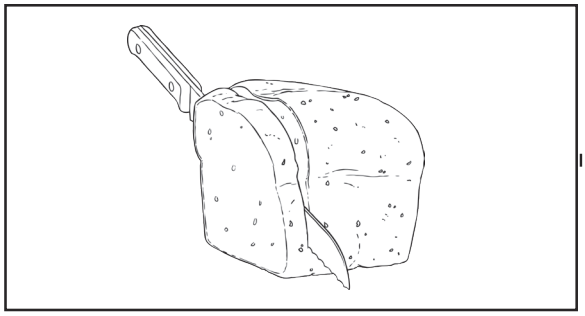

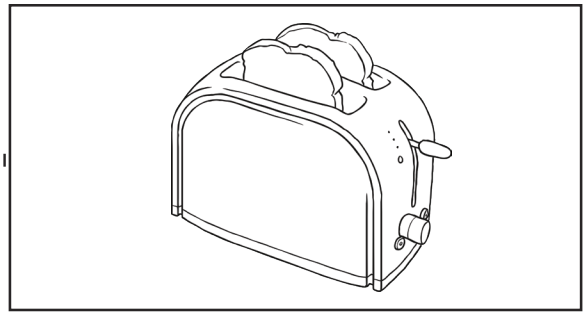

Toasting bread is _____ change.

States of Matter: Reversible Changes **Answers**

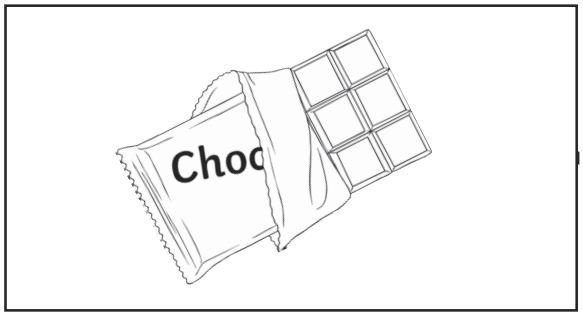

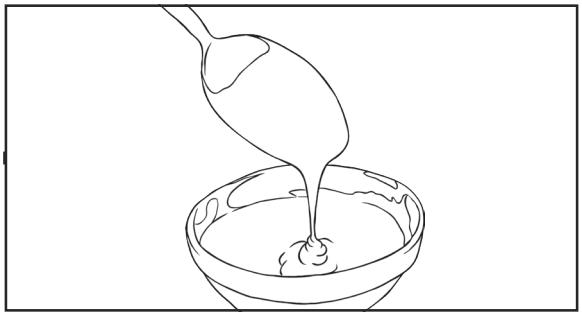

Melting chocolate is **a reversible** change.

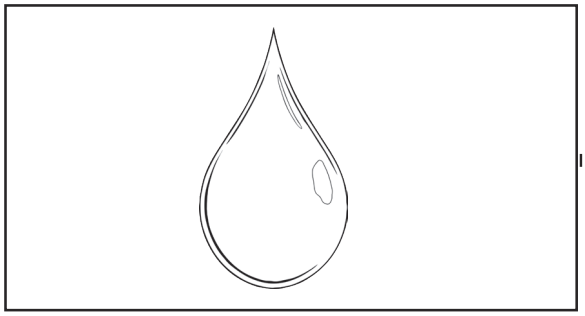

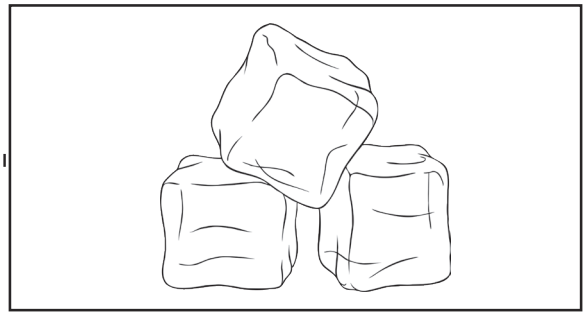

Freezing water **a reversible** change.

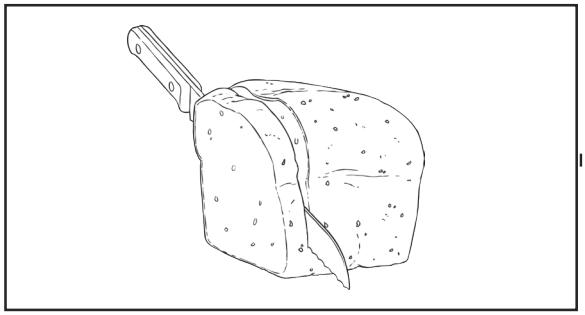

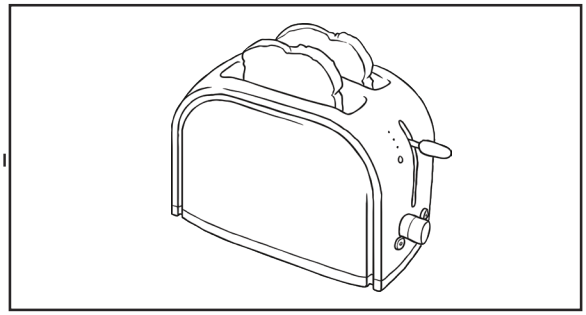

Toasting bread is **an irreversible** change.